Mengen erfassen im Zahlenraum 20

a)

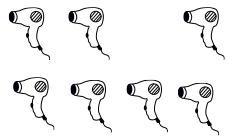

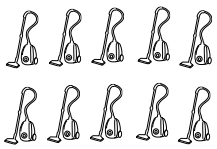

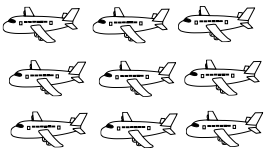

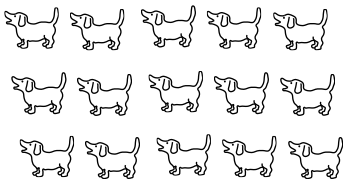

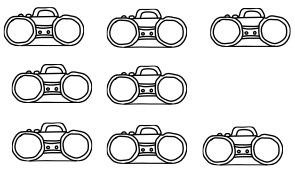

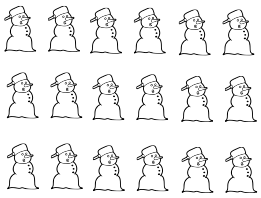

Wie viele kannst du zählen?

b) Kreise ein!

9 Sonnen

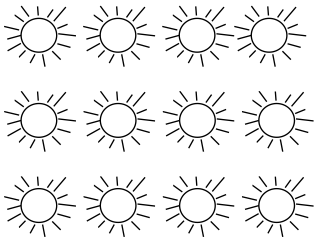

11 Gläser

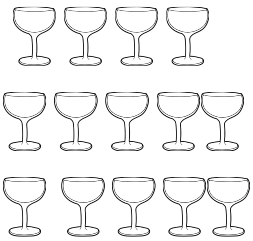

13 Smileys

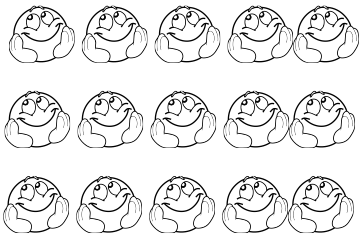

14 Fische

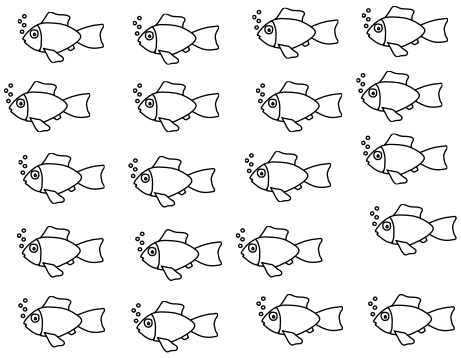

7 Camper

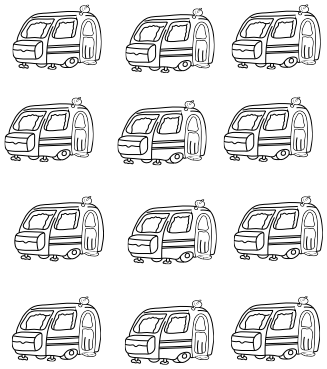

19 Bälle

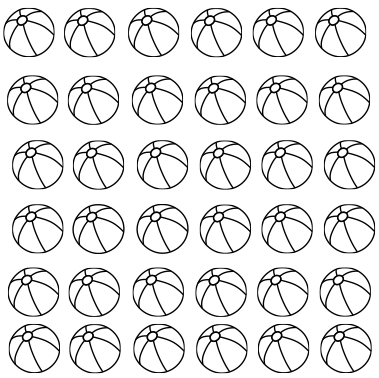